Sound Workbook

Mr. Barker

Characteristics of Sound

Speed of Sound in Different Materials (20°C and 1 atm)	
Material	**Speed (m/s)**
Air	343
Air (0 °)	331
Helium	1005
Hydrogen	1300
Water	1400
Sea Water	1560
Iron and Steel	≈ 5000
Glass	≈ 4500
Aluminum	≈ 5100
Hardwood	≈ 4000
Concrete	≈ 3000

Sound can travel through any kind of **matter**, but not through a **vacuum**.

The **speed** of sound is different in different materials; in general, it is slowest in **gases**, faster in **liquids**, and fastest in **solids**.

The speed depends somewhat on **temperature**, especially for gases.

Click here for a video on sound waves moving in various materials

Extend Page

Characteristics of Sound

Loudness: related to **intensity** of the sound wave (as the volume increases, the amplitude of the waves increases)

Sound waves are produced by vibrations that occur between 20 to 20,000 vibrations per second.

Pitch: related to **frequency**.

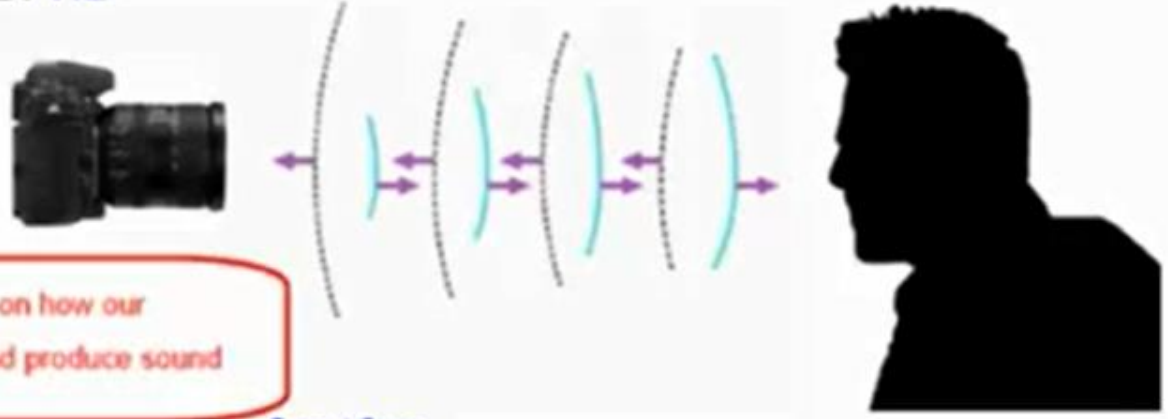

Audible range: about **20** Hz to **20,000** Hz; upper limit decreases with age

Ultrasound: above **20,000** Hz; see ultrasonic camera focusing below

Infrasound: below **20** Hz

Click here for a video on how our vocal cords vibrate and produce sound

Extend Page

1 Sound waves travel with the greatest velocity in

A gases

B liquids

C solids

Answer

Extend Page

2 Which of the following frequencies can be perceieved by humans?

A 10 Hz

B 1,000 Hz

C 100,000 Hz

Answer

Intensity of Sound: Decibels

Intensity of Different Sounds

Source of the Sound	Sound Level (dB)	Intensity (W/m^2)
Jet Plane at 30 m	140	100
Threshold of pain	135	1
Loud rock concert	120	1
Siren at 30 m	100	1×10^{-2}
Auto interior, At 90 km/ h	75	3×10^{-5}
Busy street traffic	70	1×10^{-5}
Talk, at 50 cm	65	3×10^{-6}
Quiet Radio	40	1×10^{-8}
Whisper	20	1×10^{-10}
Rustle of leaves	10	1×10^{-11}
Threshold of hearing	0	1×10^{-12}

The **intensity** of a wave is the **energy** transported per unit **time** across a unit **area**.

The human ear can detect sounds with an intensity as low as 10^{-12} W/m^2 and as high as 1 W/m^2. Perceived **loudness**, however, is not proportional to the intensity.

Extend Page

Intensity of Sound: Decibels

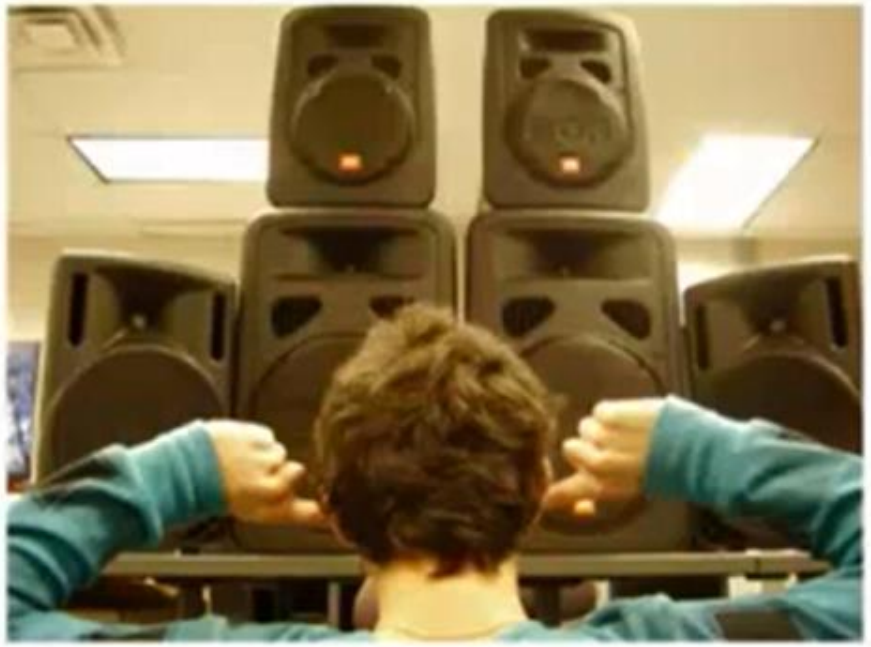

An increase in sound level of 3 dB, which is a **doubling** in intensity, is a very small change in loudness.
In open areas, the **intensity** of sound diminishes with distance:

$$I \propto \frac{1}{r^2}$$

However, in **enclosed** spaces this is complicated by **reflections**, and if sound travels through air the higher frequencies get preferentially **absorbed**.

Extend Page

3 Doubling the distance from a sound source will change the intensity (volume) by a factor of the original value

A 2

B 4

C 1/4

D 1/2

Answer

Extend Page

4 As you walk toward a sound source the volume will

A increase

B decrease

C will not change

Answer

Extend Page

5 Doubling the distance from a sound source will change the intensity (volume) by a factor of the original value

A 2

B 4

C 1/4

D 1/2

Answer

Extend Page

6 Cutting the distance from a sound source by a factor of 1/3 will change the intensity (volume) by a factor of the original value

A 3

B 9

C 1/3

D 1/9

Answer

Extend Page

The Ear and Its Response; Loudness

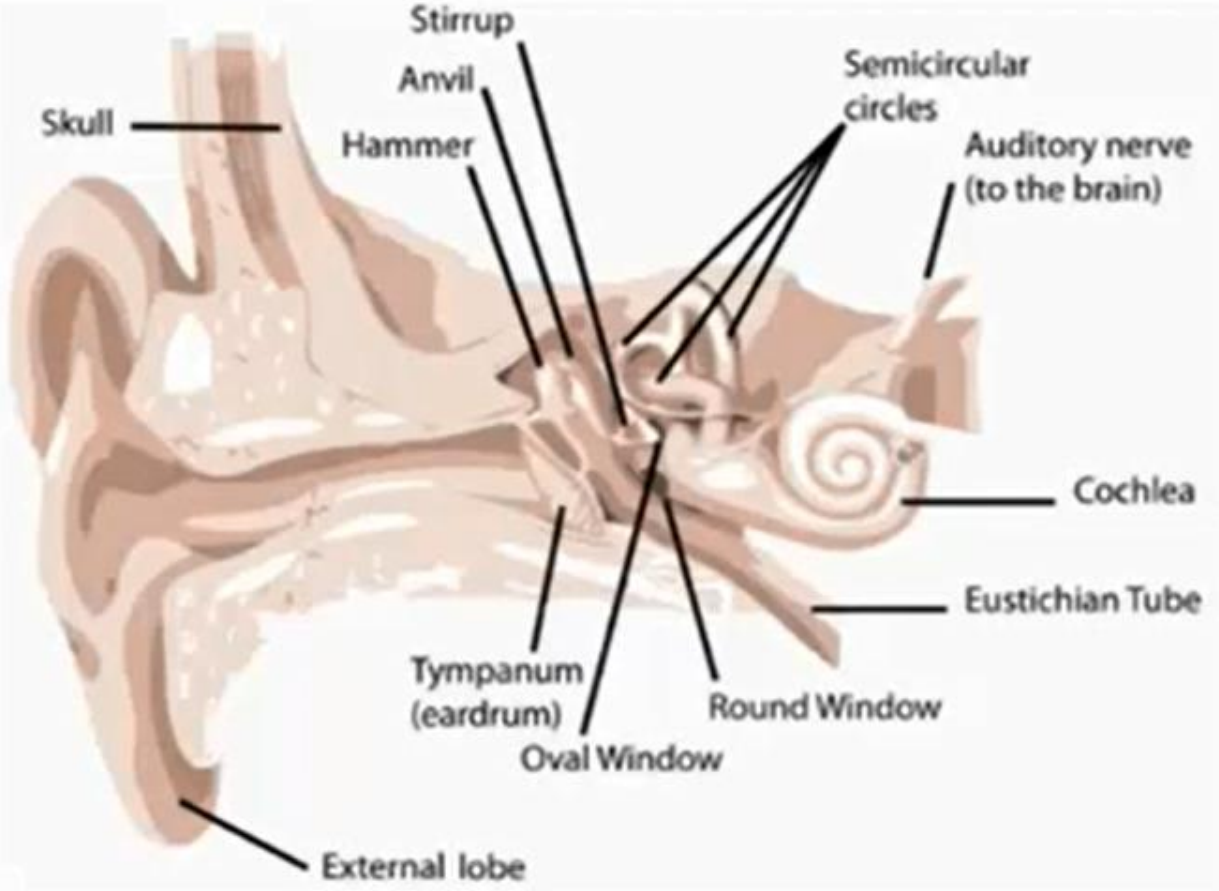

Extend Page

The Ear and Its Response; Loudness

Outer ear: sound waves travel down the **ear canal** to the **eardrum**, which vibrates in response

Middle ear: **hammer**, **anvil**, and **stirrup** transfer vibrations to inner ear

Inner ear: **cochlea** transforms vibrational energy to electrical energy and sends signals to the brain

Click here for a video on hearing

Extend Page

The Ear and its Response; Loudness

The ear's **sensitivity** varies with **frequency**.

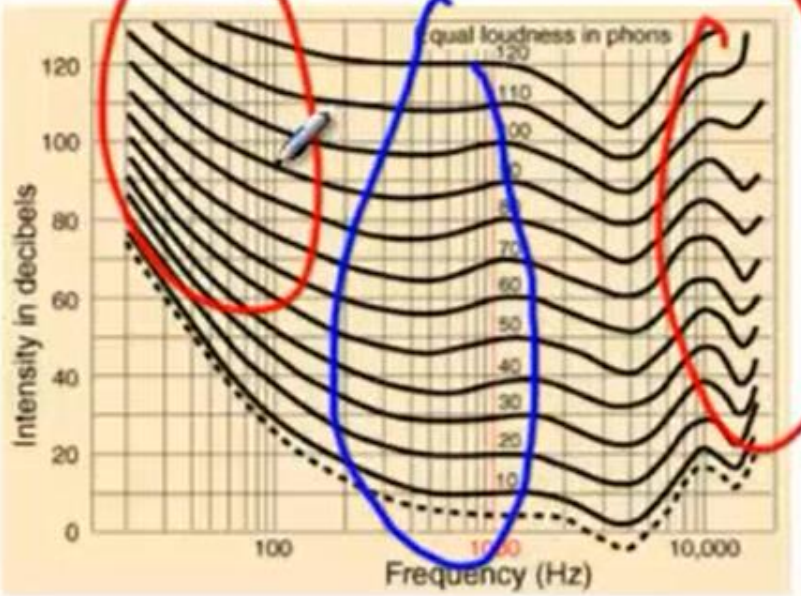

These curves translate the intensity into sound level at different frequencies.

Extend Page

Sources of Sound: Vibrating Strings and Air Columns

Musical instruments produce sounds in various ways – vibrating **strings**, vibrating **membranes**, vibrating metal or wood **shapes**, vibrating **air columns**.

The vibration may be started by **plucking**, **striking**, **bowing**, or **blowing**. The vibrations are transmitted to the air and then to our ears.

Extend Page

Sources of Sound: Vibrating Strings and Air Columns

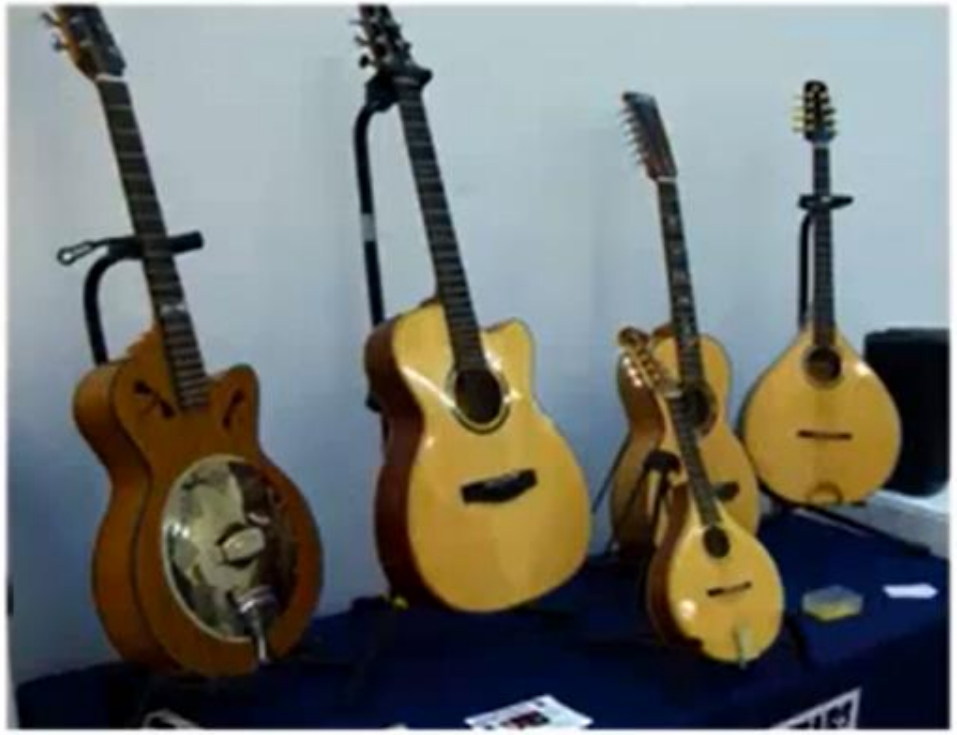

The strings on a guitar can be effectively **shortened** by fingering, raising the fundamental pitch.

The **pitch** of a string of a given length can also be altered by using a string of different **density**.

Click here for a video on guitar string pitch

Extend Page

Sources of Sound: Vibrating Strings and Air Columns

Length

Pitch

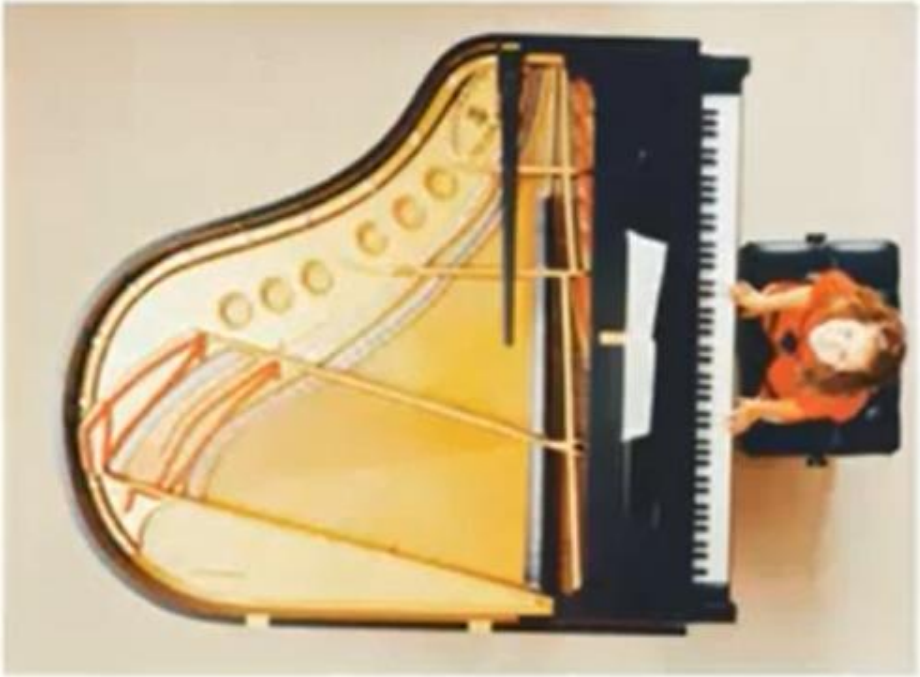

A piano uses both methods to cover its more than seven-octave range – the lower strings (at bottom) are both much **longer** and much **thicker** than the higher ones.

The product of length and pitch is a constant.

Observe relationship between wavelength and frequency

Extend Page

Sources of Sound: Vibrating Strings and Air Columns

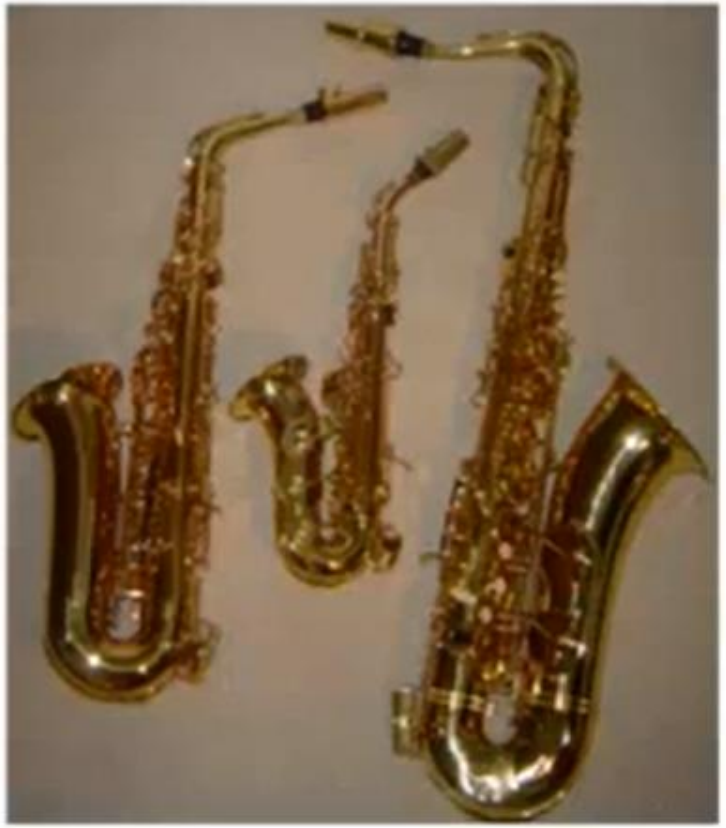

Wind instruments create sound through standing waves in a column of air.

Click here for a video on sound in air columns

Extend Page

Sources of Sound:
Vibrating Strings and Air Columns

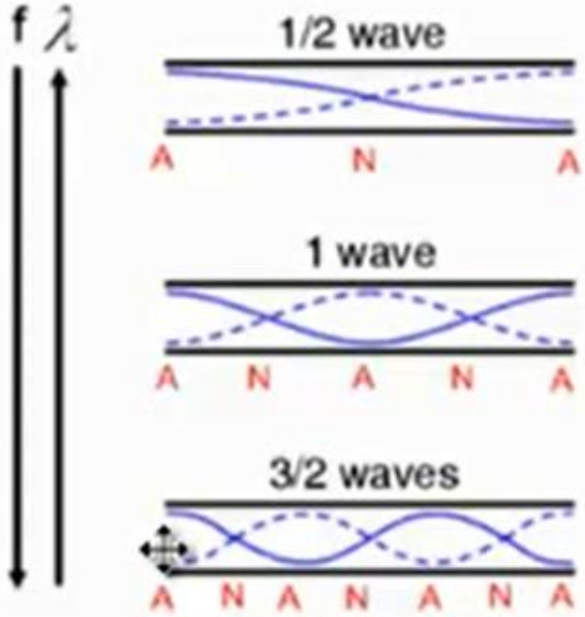

A tube **open** at both ends (most wind instruments) has pressure **nodes**, and therefore displacement **antinodes**, at the ends.

$$\lambda = 2L \qquad f' = \frac{v}{\lambda} = \frac{v}{2L} = f$$

$$\lambda = L \qquad f' = \frac{v}{\lambda} = \frac{v}{L} = 2f$$

$$\lambda = \frac{2}{3}L \qquad f' = \frac{v}{\lambda} = \frac{3v}{2L} = 3f$$

Extend Page

7 A sound wave resonates in a tube of length 2m with two open ends. What is the wavelength of the lowest resonating frequency of the tube?

A 1m

B 1.5m

C 2m

D 4m

E 8m

Answer

Extend Page

8 A sound wave resonates in a tube of length 2m with two open ends. What is the lowest resonating frequency of the tube if the speed of sound in air is 340m/s?

Answer

Extend Page

9 A sound wave resonates in a tube of length 6m with two open ends. What is the wavelength of the lowest resonating frequency of the tube?

A 6m

B 12m

C 18m

D 24m

E 3m

Answer

3:14 / 5:04

10 A sound wave resonates in a tube of length 6m with two open ends. What is the lowest resonating frequency of the tube if the speed of sound in air is 340m/s?

Answer

Extend Page

Sources of Sound: Vibrating Strings and Air Columns

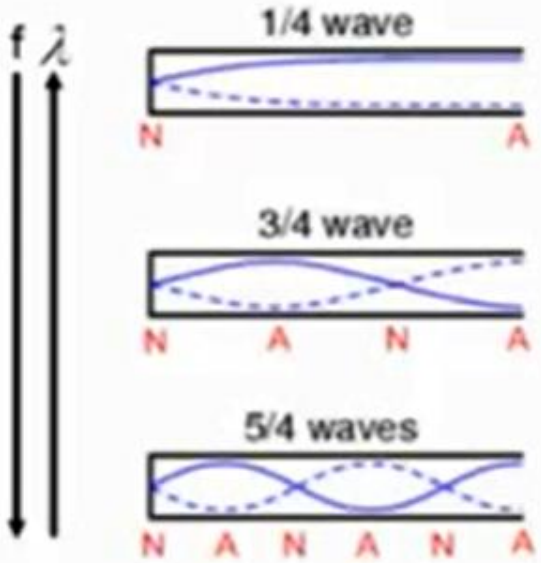

A tube **closed** at one end (some organ pipes) has a displacement **node** (and pressure **antinode**) at the closed end.

$$\lambda = 4L \qquad f' = \frac{v}{\lambda} = \frac{v}{4L} = f$$

$$\lambda = \frac{4}{3}L \qquad f' = \frac{v}{\lambda} = \frac{3v}{4L} = 3f$$

$$\lambda = \frac{4}{5}L \qquad f' = \frac{v}{\lambda} = \frac{5v}{4L} = 5f$$

Extend Page

Sources of Sound: Closed Tubes

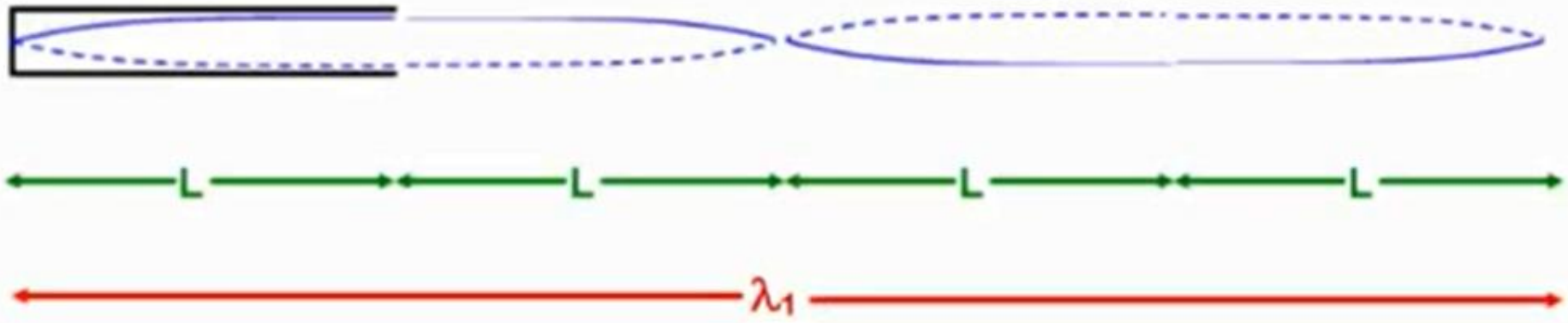

$\lambda_1 = 4L$; $\lambda_n = 4L/n$ $n = 1, 3, 5, \ldots$ $4L, 4L/3, 4L/5, \ldots$

$v = \lambda f$

$f_n = nf_1$; $n = 1, 3, 5, \ldots$ $f_1, 3f_1, 5f_1, \ldots$

Extend Page

11 A sound wave resonates in a tube of length 2m with one open end. What is the wavelength of the lowest resonating frequency of the tube?

A 1m

B 1.5m

C 2m

D 4m

E 8m

Answer

Extend Page

12 A sound wave resonates in a tube of length 2m with one open end. What is the lowest resonating frequency of the tube if the speed of sound in air is 340 m/s?

Answer

Extend Page

13 A sound wave resonates in a tube of length 2m with one open end. What is the next lowest resonating frequency of the tube if the speed of sound in air is 340 m/s?

Answer

Extend Page

14 A sound wave resonates in a tube of length 1/2m with one open end. What is the wavelength of the lowest
resonating frequency of the tube?

A 1m

B 1.5m

C 2m

D 4m

E 8m

Answer

Extend Page

15 A sound wave resonates in a tube of length 1/2m with one open end. What is the lowest resonating frequency of the tube if the speed of sound in air is 340 m/s?

Answer

Extend Page

16 A sound wave resonates in a tube of length 1/2m with one open end. What is the next lowest resonating frequency of the tube if the speed of sound in air is 340 m/s?

Answer

Extend Page

Quality of Sound, and Noise; Superposition

So why does a trumpet sound different from a flute? The answer lies in **overtones** – which ones are present, and how strong they are, makes a big difference.

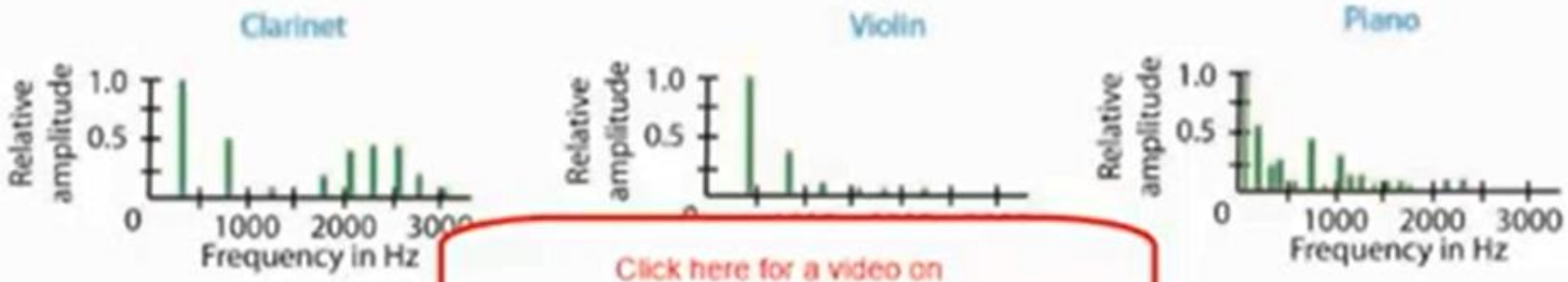

The plot below shows **frequency** spectra for a **clarinet**, a **piano**, and a **violin**. The differences in overtone strength are apparent.

Click here for a video on sound and timbre

Extend Page

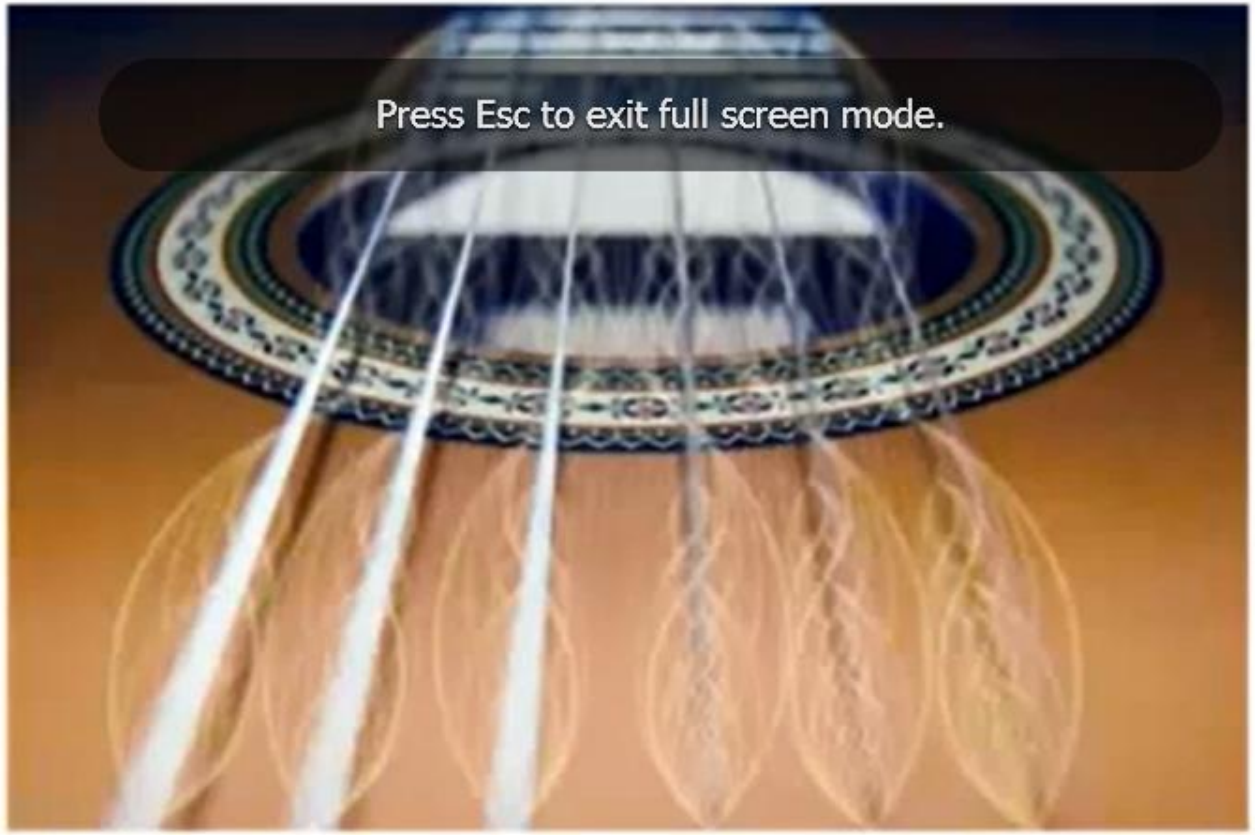

Musical instruments have characteristic sounds due to the relative amounts of each harmonic present. Notice that the guitar sting contains many standing waves of a variety of frequencies. What we hear is the mixture of these frequencies and this is called timbre. (Pronounced "Tamber")

Extend Page

Problem Solving: Open and closed tubes

1. Note if the tube is open or closed.
2. Determine λ_1; 2L or open tubes, 4L for closed tubes.
3. Use v to determine f_1.
4. For open tubes, harmonics are multiples of f_1.
5. For closed tubes, harmonics are odd multiples of f_1.

Extend Page

Interference; Principle of Superposition

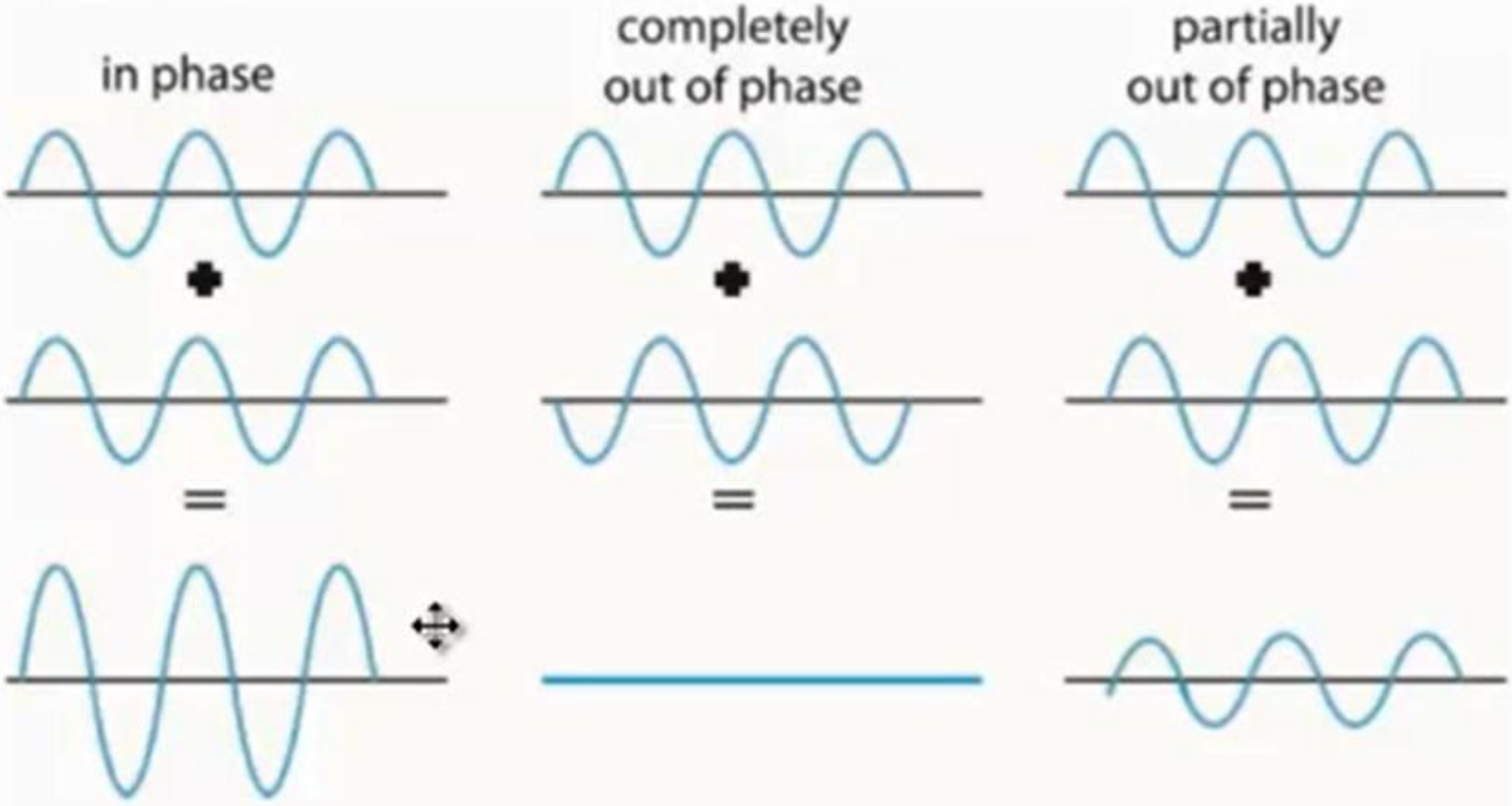

These figures show the sum of two waves. In (a) they add **constructively**; in (b) they add **destructively**; and in (c) they add **partially destructively**.

Extend Page

Interference

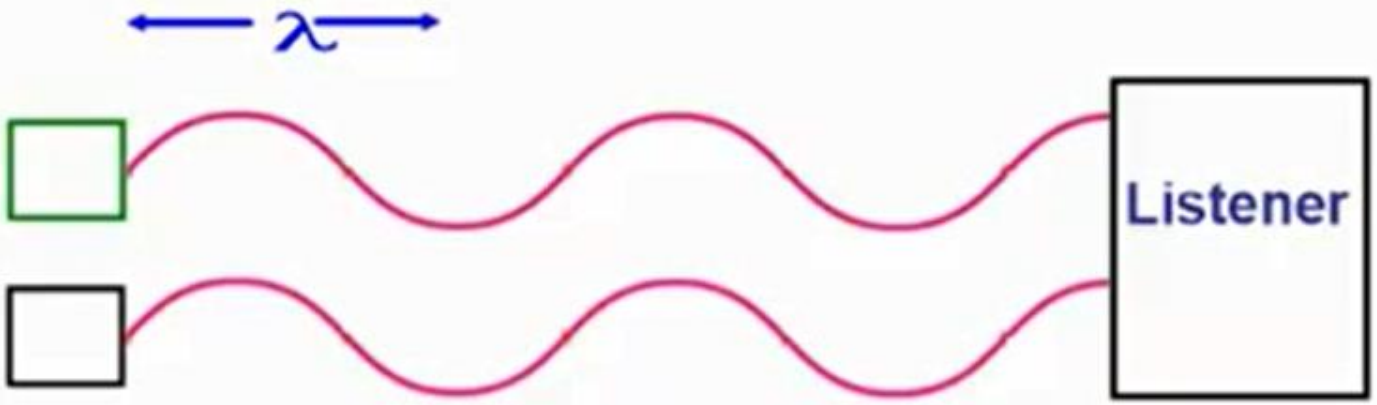

If two sources emit the same wavelength sound, and it travels the same distance to the listener, they will add together, constructively interfere.

17 When sound waves emitted from a source travel similar distances to a listerner they will interfere...

A Constructively

B Destructively

Extend Page

18 When waves emitted from two sound sources travel distances that differ by one-half of a wavelength to the listener...

A constructively

B destructively

Extend Page

Interference

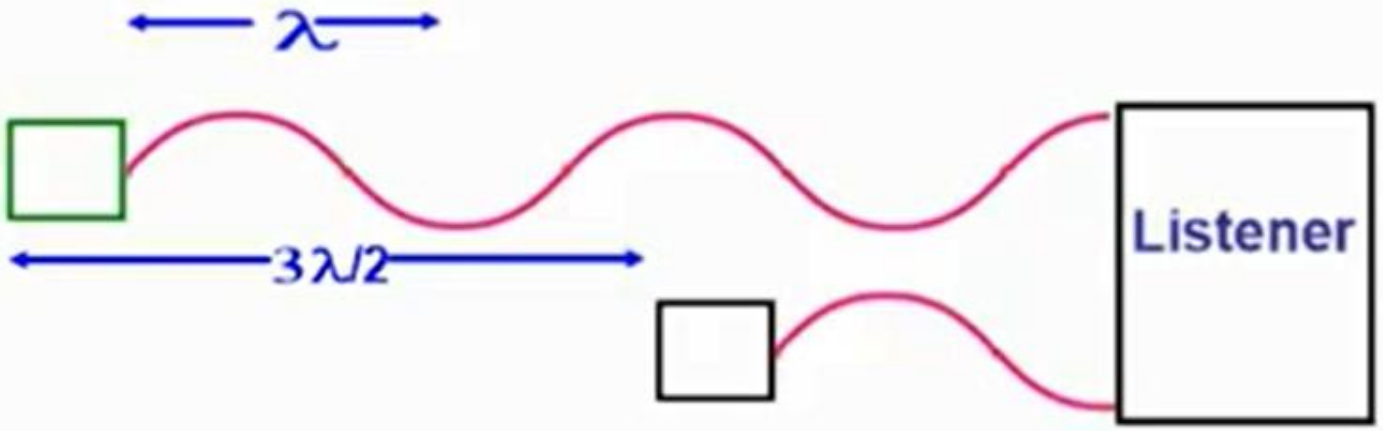

Any odd multiple of 1/2 λ results in destructive interference

Extend Page

Interference

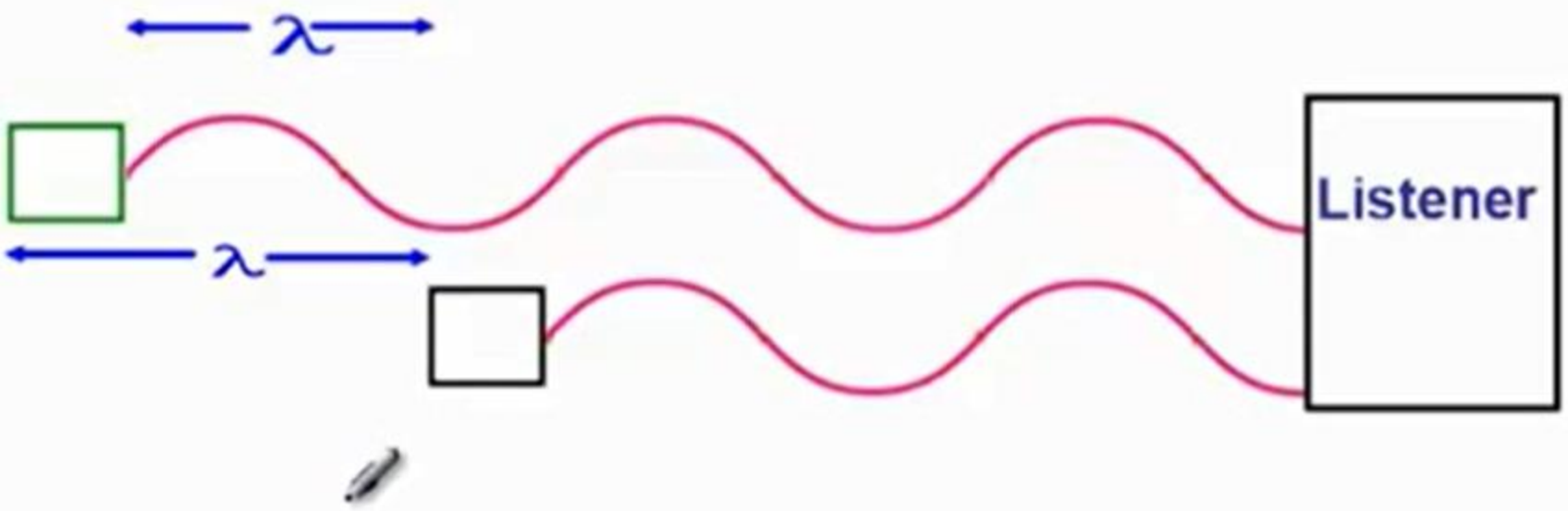

If two sources emit the same wavelength sound, and the path length to the listener is λ different, they will constructively interfere, the combined sound will be louder.

19 If two travelling waves arrive at a listener's location out of phase by 1/2 wavelengths they will experience

A Constructive Interference

B Destructive Interference

20 If two traveling waves arrive at a listener's location after traveling distances that differ by 2 wavelengths. The listener will experience

A Constructive Interference

B Destructive Interference

Sound_Waves_Presentation-2013-07-10 (2) * - SMART Notebook
Tools Response Add-ons Help

Interference of Sound Waves

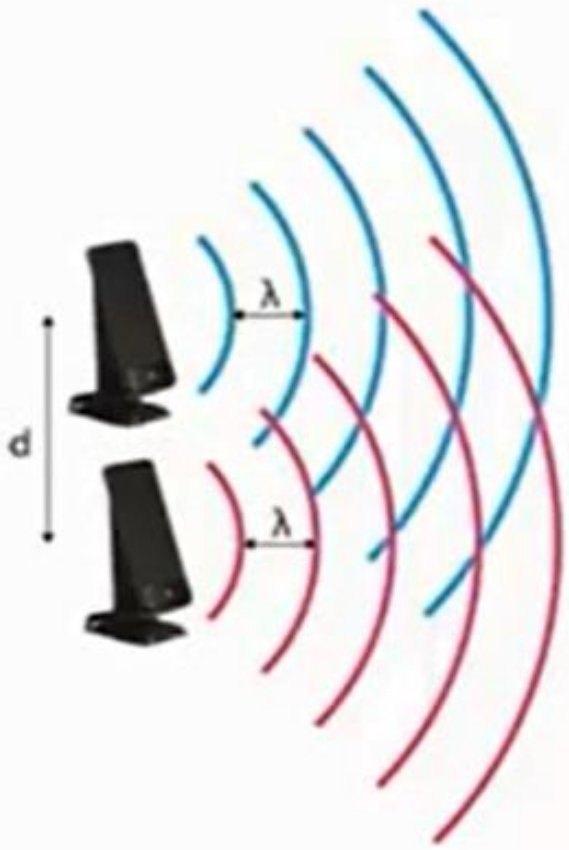

Sound waves interfere in the same way that other waves do in space.

Sound_Waves_Presentation-2013-07-10 (2) * - SMART Notebook
Tools Response Add-ons Help

Interference of Sound Waves

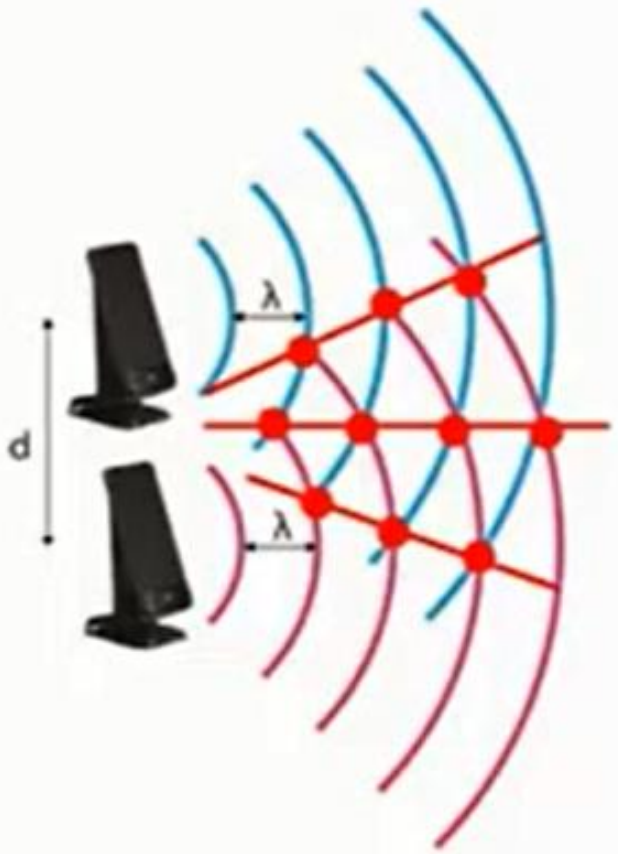

Constructive interference occurs when two crests meet and destructive interference occurs where a crest and a trough meet.

This means that when a listener is located where constructive interference is occurring, there will be a loud spot.

And that when a listener is located where destructive interference is occurring, there will be little or no sound.

● constructive interference (loud)

Sound_Waves_Presentation-2013-07-10 (2) * - SMART Notebook
ls Response Add-ons Help

Interference of Sound Waves

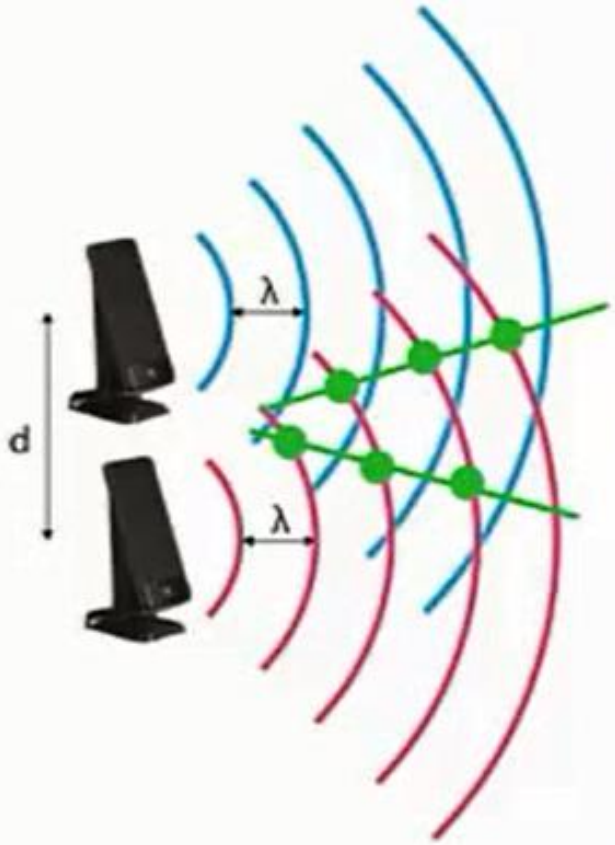

Constructive interference occurs when two crests meet and destructive interference occurs where a crest and a trough meet.

This means that when a listener is located where constructive interference is occurring, there will be a loud spot.

And that when a listener is located where destructive interference is occurring, there will be little or no sound.

- destructive interference (loud)

Extend Page

Sound_Waves_Presentation-2013-07-10 (2) * - SMART Notebook
Tools Response Add-ons Help

Interference of Sound Waves

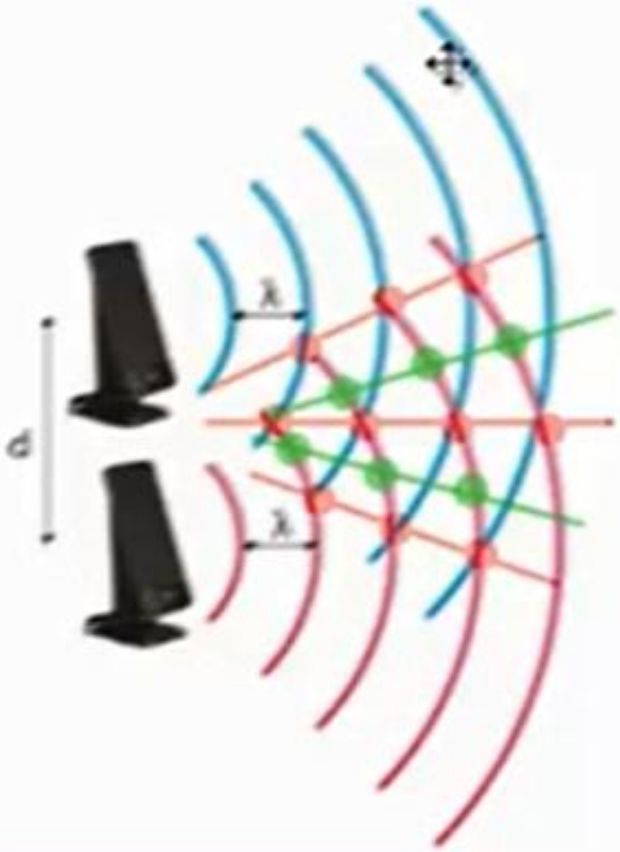

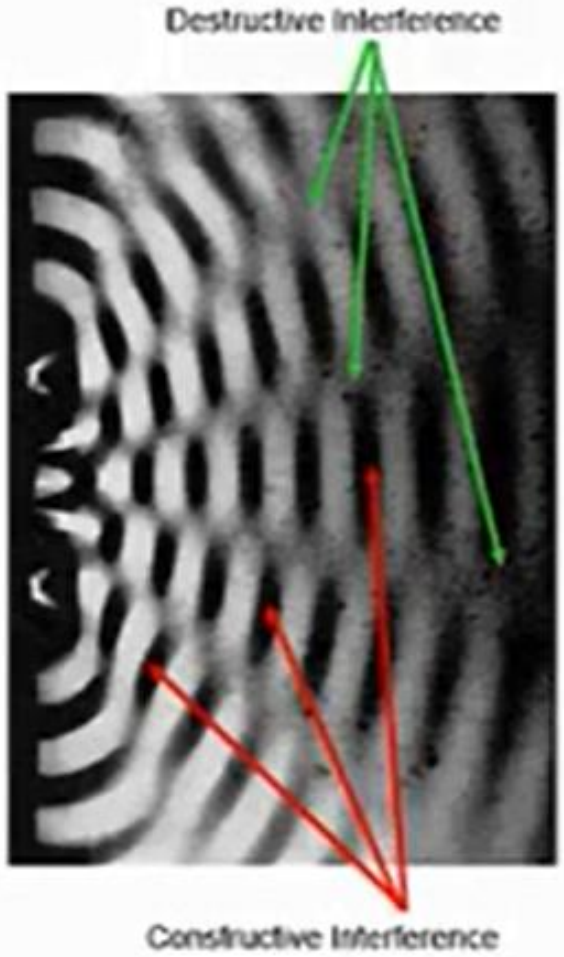

Click here for a PhET simulation
Sound and Interference

Extend Page

Sound_Waves_Presentation-2013-07-10 (2) * - SMART Notebook
Tools Response Add-ons Help

Interference of Sound Waves

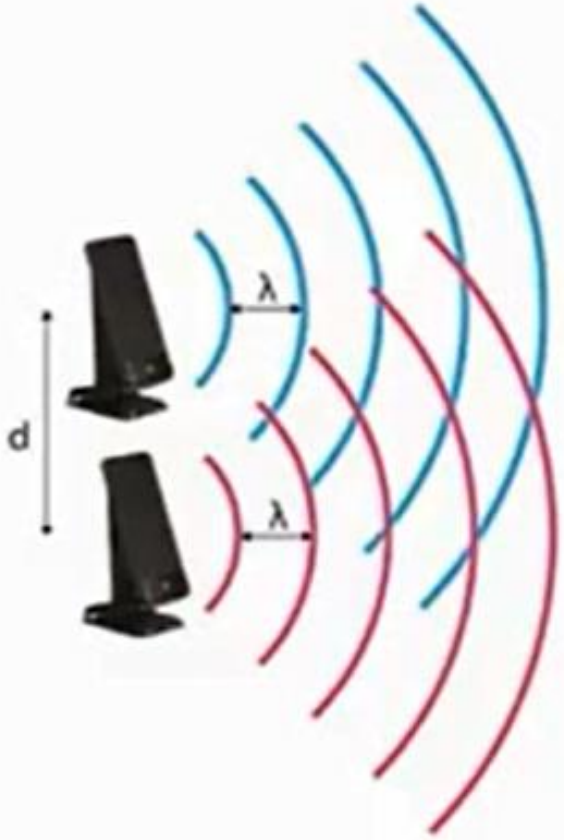

Constructive interference occurs when two crests meet and destructive interference occurs where a crest and a trough meet.

This means that when a listener is located where **constructive interference** is occurring, there will be a **loud spot**.

And that when a listener is located where **destructive interference** is occurring, there will be **little or no sound**.

Extend Page

Sound_Waves_Presentation-2013-07-10 (2) * - SMART Notebook
Tools Response Add-ons Help

Interference of Sound Waves

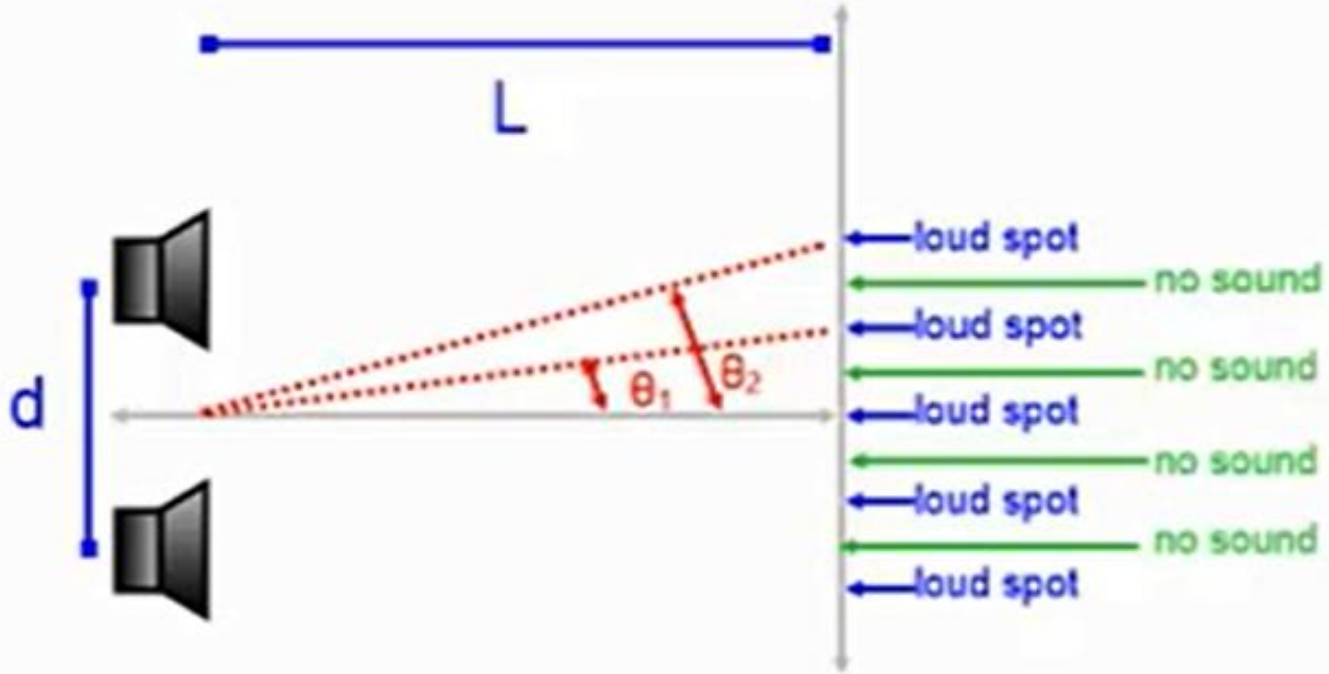

You can see that the interference alternates between loud spots and spots of no sound.

Sound_Waves_Presentation-2013-07-10 (2) * - SMART Notebook
Tools Response Add-ons Help

Interference of Sound Waves

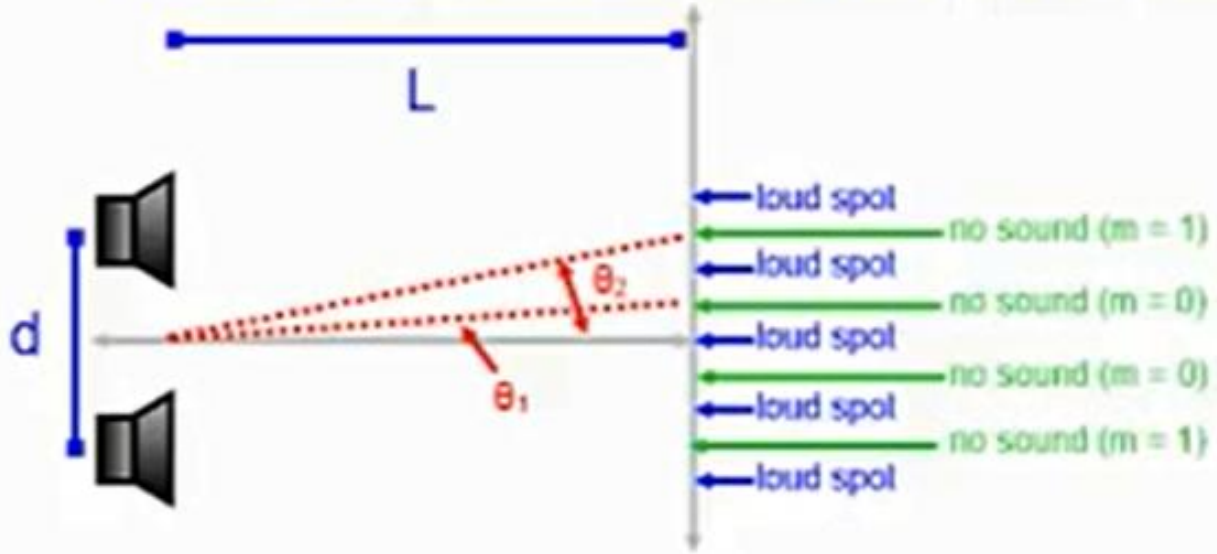

A destructive interference pattern is given by: $d \sin\theta = (m + \frac{1}{2})\lambda$

For small angles $\sin\theta = \tan\theta$ so: $dx/L \approx (m+\frac{1}{2})\lambda$

Where m is called the order of the interference fringe and x is the location of the spot with no sound is heard.

Extend Page

21 Two speakers seperated by a distance of 2m are placed at a distance 5m from a wall. The speakers are generating a sound with a frequency of 1500 Hz.

What is the wavelength of the sound wave?

Answer

22 Two speakers seperated by a distance of 2m are placed at a distance 5m from a wall. The speakers are generating a sound with a frequency of 1500 Hz.

What is the distance between what is the distance between the central maximum and the first place when a listener detects no sound?

Answer

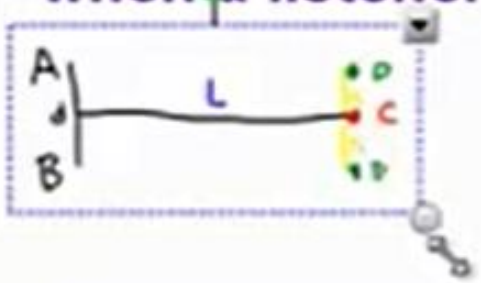

23 Two speakers seperated by a distance of 2m are placed at a distance 5m from a wall. The speakers are generating a sound with a frequency of 1500 Hz.

$\lambda = .23m$

What is the distance between what is the distance between the central maximum and the first place when a listener detects no sound?

Answer

Sound_Waves_Presentation-2013-07-10 (2) * - SMART Notebook
Tools Response Add-ons Help

Interference of Sound Waves; Beats

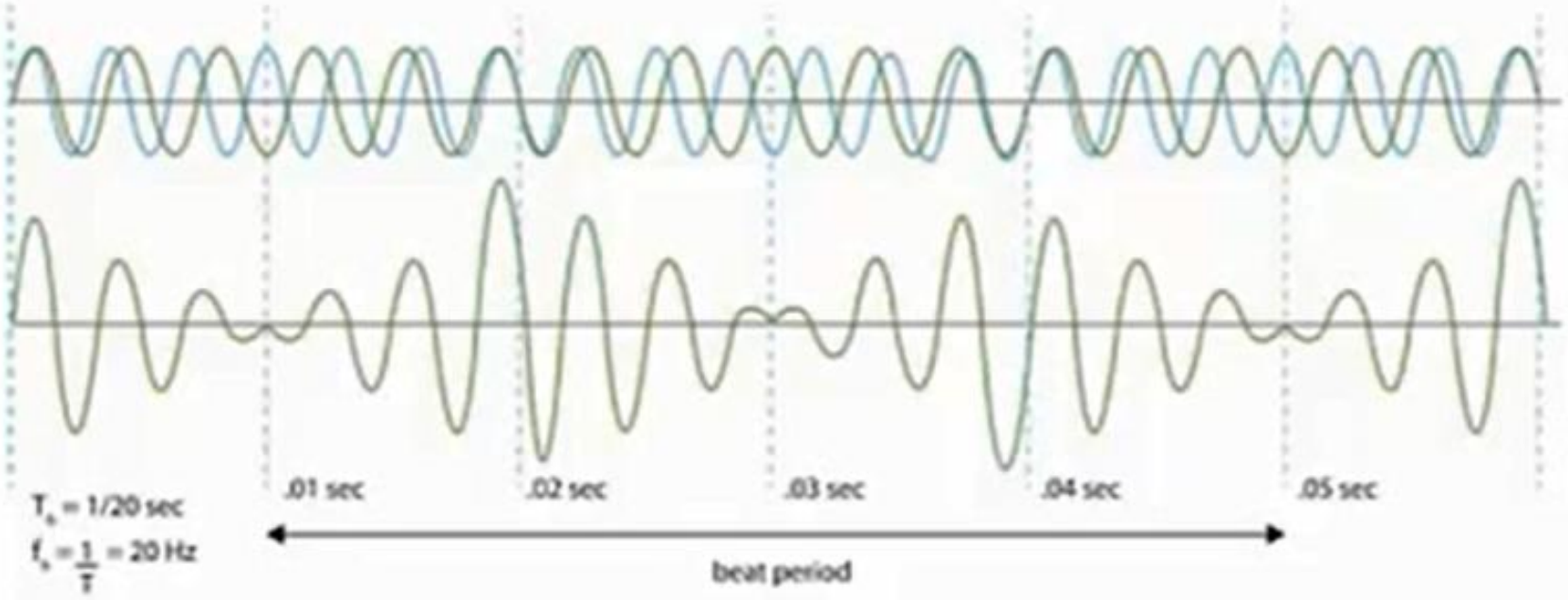

Waves can also interfere in **time**, causing a phenomenon called **beats**. Beats are the slow "envelope" around two waves that are relatively close in frequency.

In general, the beat frequency is the **difference** in frequency of the two waves.

Extend Page

Sound_Waves_Presentation-2013-07-10 (2) * - SMART Notebook
Tools Response Add-ons Help

Interference of Sound Waves; Beats

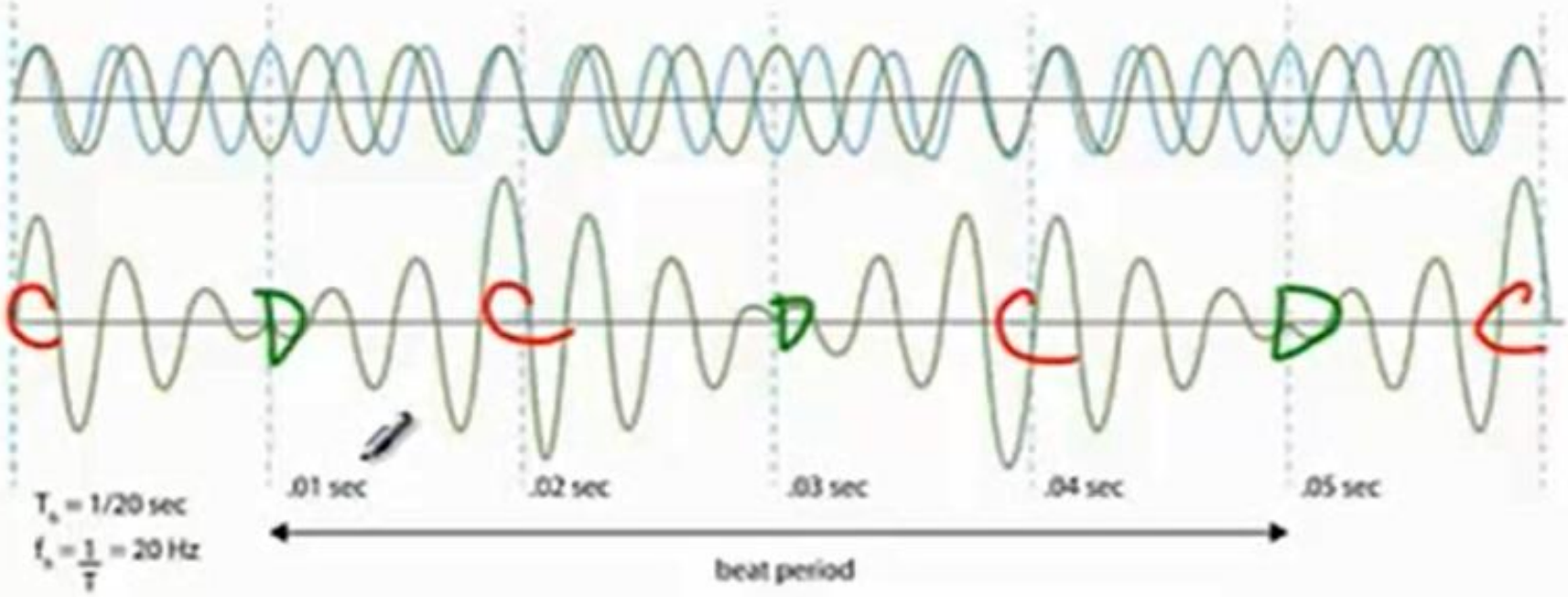

Waves can also interfere in **time**, causing a phenomenon called **beats**. Beats are the slow "envelope" around two waves that are relatively close in frequency.

In general, the beat frequency is the **difference** in frequency of the two waves.

27 Two tuning forks produce two frequencies of 500 Hz and 450 Hz. What is the beat frequency?

Answer

28 Two tuning forks produce two frequencies of 50 Hz and 48Hz. What is the beat frequency?

Answer

Sound_Waves_Presentation-2013-07-10 (2) * - SMART Notebook
Tools Response Add-ons Help

Doppler Effect

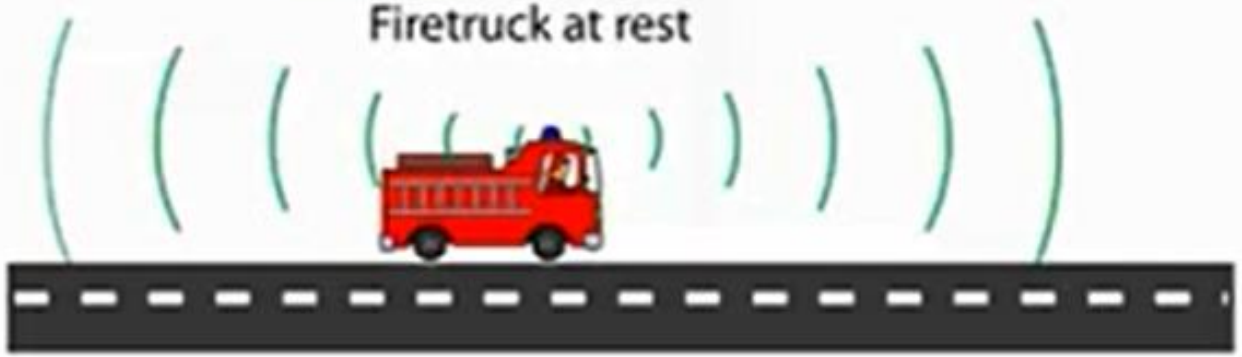

The Doppler effect occurs when a source of sound is moving with respect to an observer.

Firetruck at rest

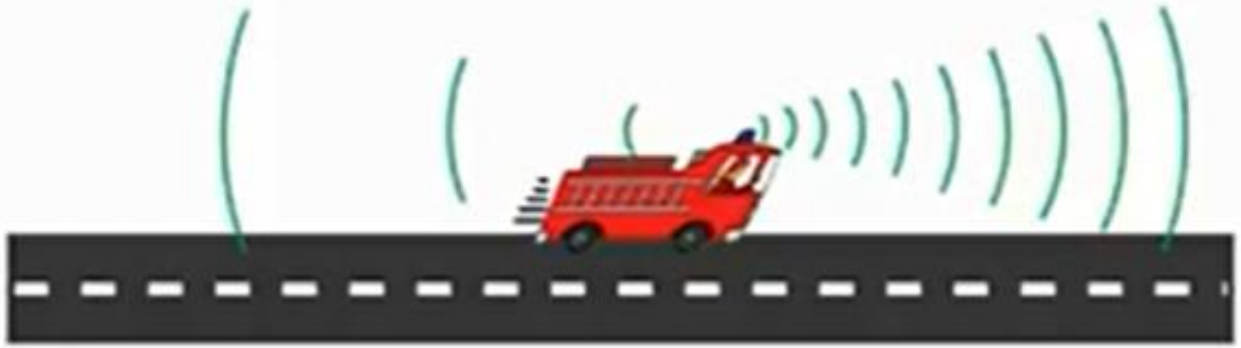

Firetruck in motion

Click here for a video on the doppler effect

Return Page

Doppler Effect

As can be seen in the previous image, a source moving toward an observer has a higher frequency and shorter wavelength; the opposite is true when a source is moving away from an observer.

29 If a sound source is moving toward the listener. The listener will experience an _____ in the pitch of sound that he or she hears.

A increase

B decrease

30 If a sound source is moving away from the listener. The listener will experience an _____ in the pitch of sound that he or she hears.

A increase

B decrease

Doppler Effect

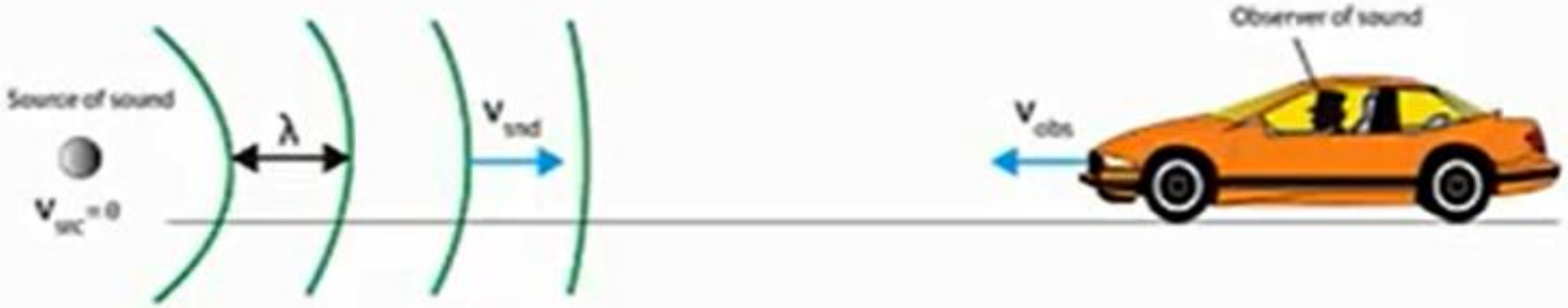

If the **observer** is moving with respect to the source, things are a bit different. The **wavelength** remains the same, but the wave **speed** is different for the observer.

However, the effect is much the same. The observed frequency goes up as you go towards a sound source, and down if you go way from one.

Shock Waves and the Sonic Boom

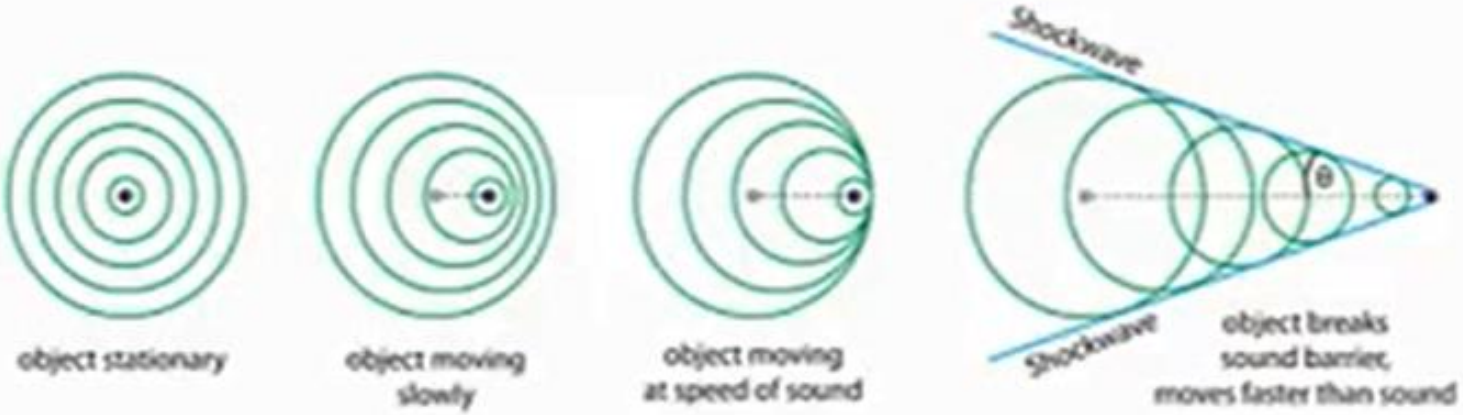

If a source is moving **faster** than the **wave speed** in a medium, waves cannot keep up and a **shock wave** is formed.

Click here for a video on the sound barrier

Extend Page

Shock Waves and the Sonic Boom

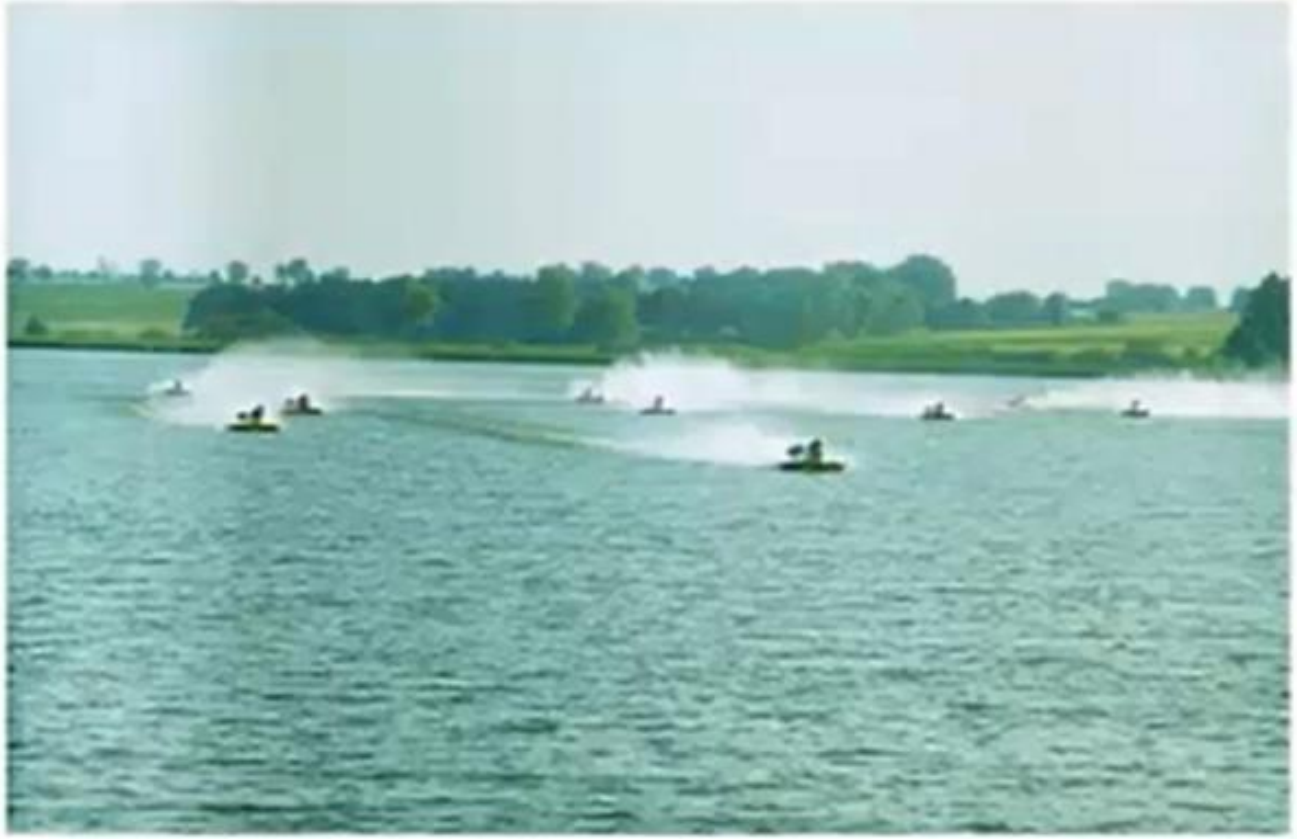

Shock waves are analogous to the **bow waves** produced by a boat going faster than the wave speed in water.

Sound_Waves_Presentation-2013-07-10 (2) * - SMART Notebook
Format Tools Response Add-ons Help

Shock Waves and the Sonic Boom

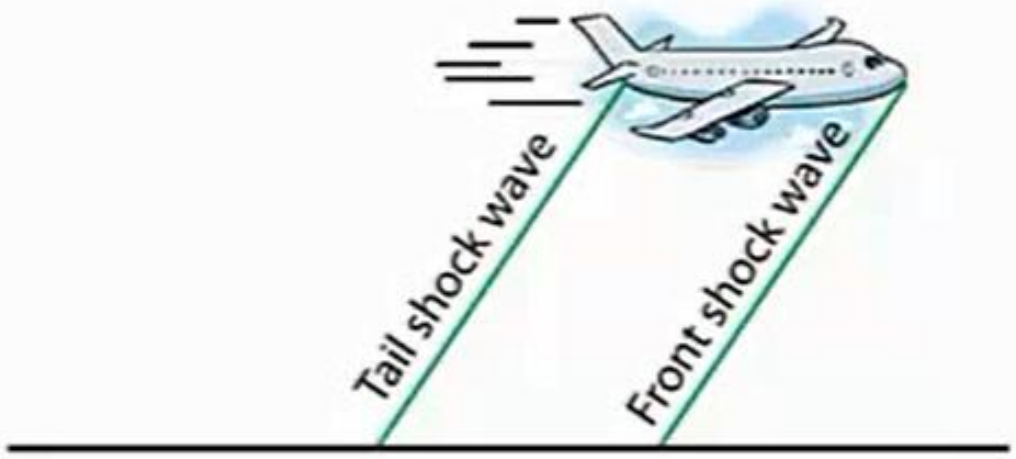

Aircraft exceeding the speed of sound in air will produce two sonic booms, one from the front and one from the tail.

Extend Page

Summary (1 of 2)

- Sound is a longitudinal wave in a medium.
- The pitch of the sound depends on the frequency.
- The loudness of the sound depends on the intensity and also on the sensitivity of the ear.
- The strings on stringed instruments produce a fundamental tone whose wavelength is twice the length of the string; there are also various harmonics present.

Sound_Waves_Presentation-2013-07-10 (2) * - SMART Notebook
ools Response Add-ons Help

Summary (2 of 2)

- Wind instruments have a vibrating column of air when played. If the tube is open, the fundamental is twice its length; if it is closed the fundamental is four times the tube length.
- Sound waves exhibit interference; if two sounds are at slightly different frequencies they produce beats.
- The Doppler effect is the shift in frequency of a sound due to motion of the source or the observer.

Extend Page